Guess the type of ship or boat represented

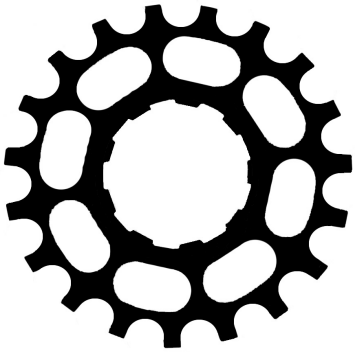

One

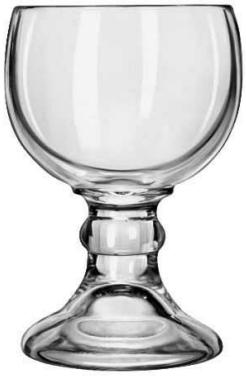

Two

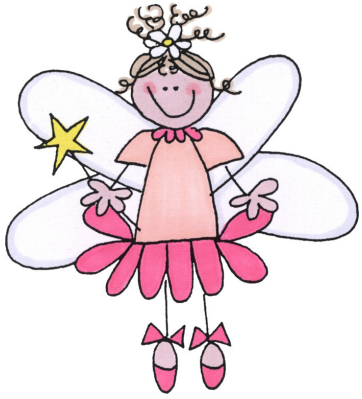

Three

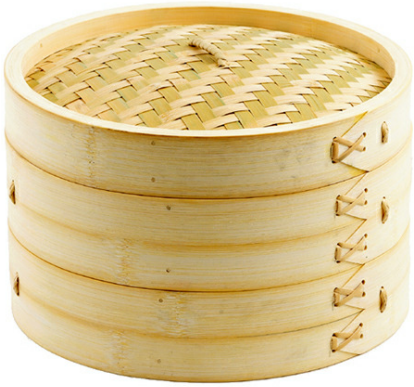

Four

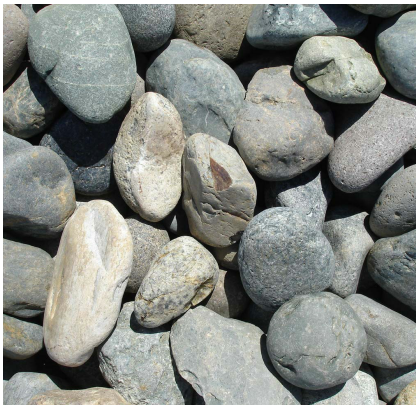

Five

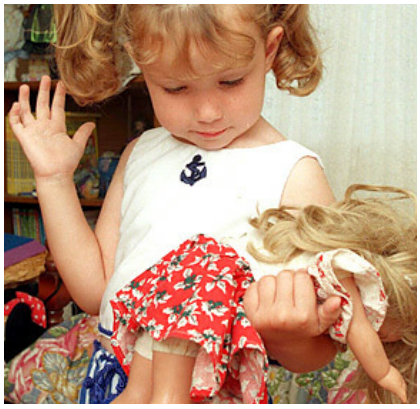

Six

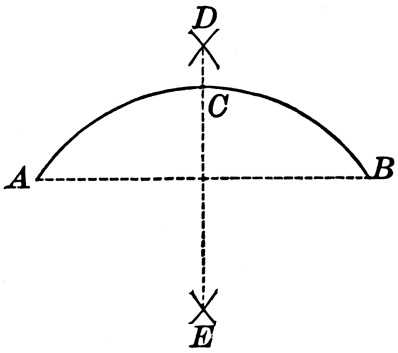

Seven

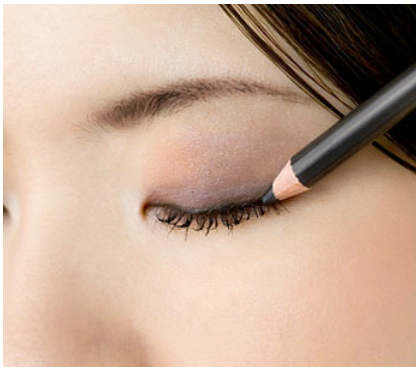

Eight

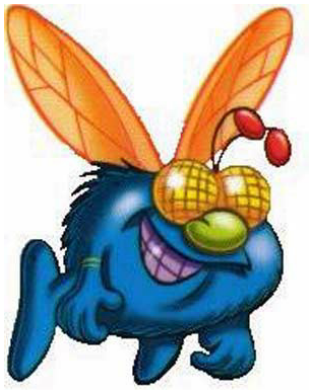

Nine

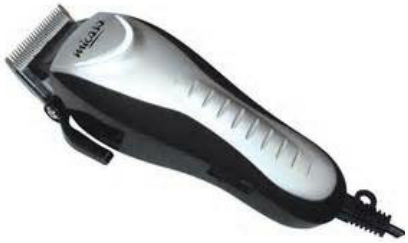

Ten

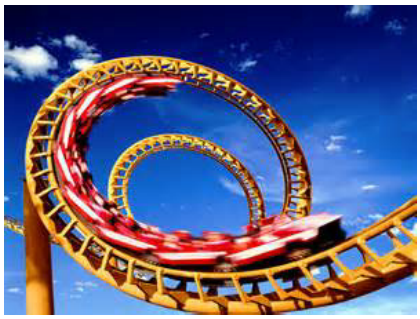

Eleven

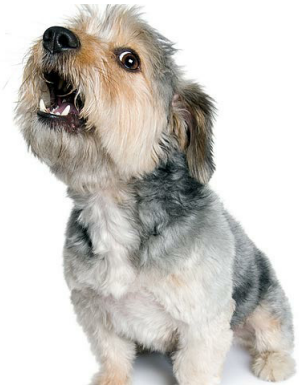

Twelve

Guess the type of ship or boat represented

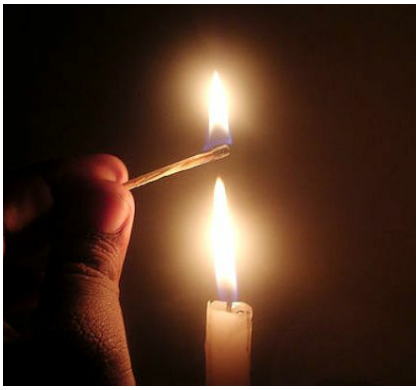

Thirteen

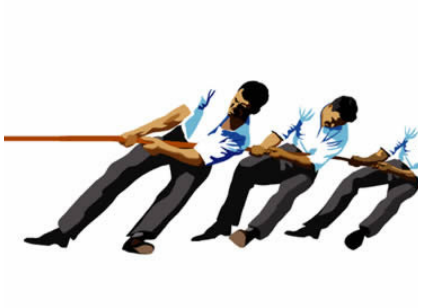

Fourteen

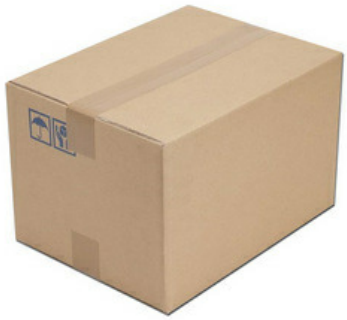

Fifteen

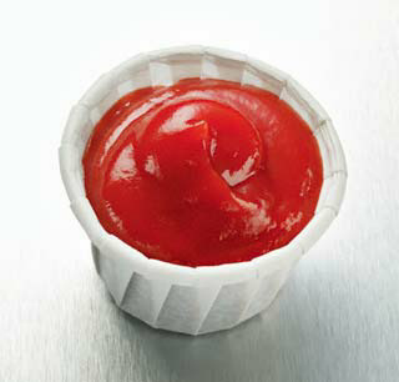

Sixteen

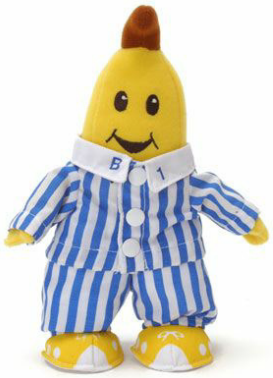

Seventeen

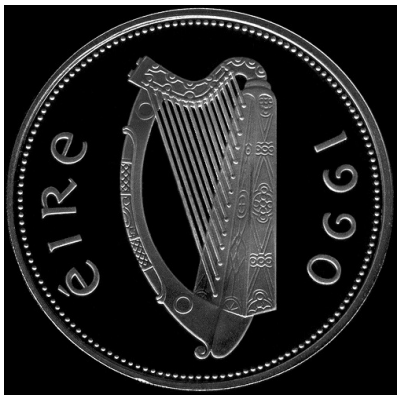

Eighteen

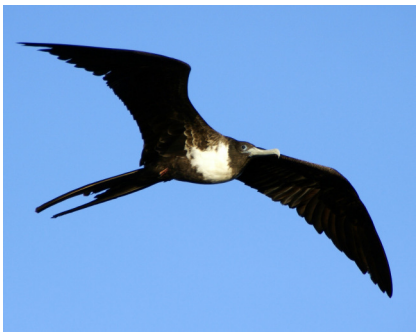

Nineteen

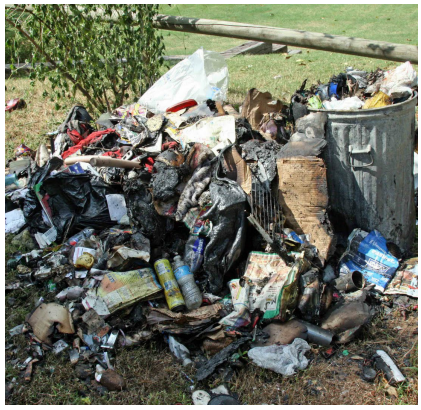

Twenty

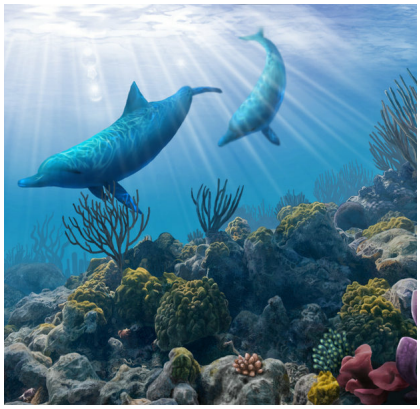

Twenty One

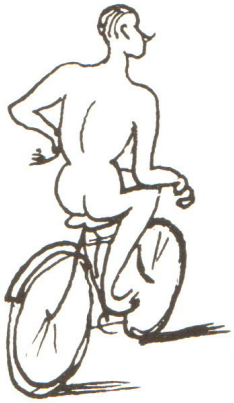

Twenty two

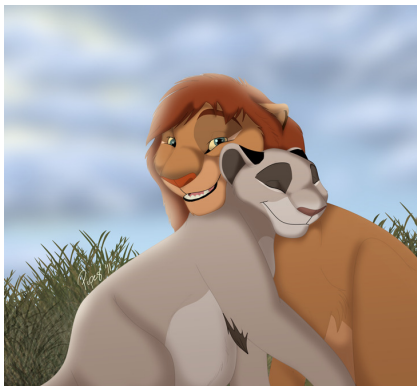

Twenty Three

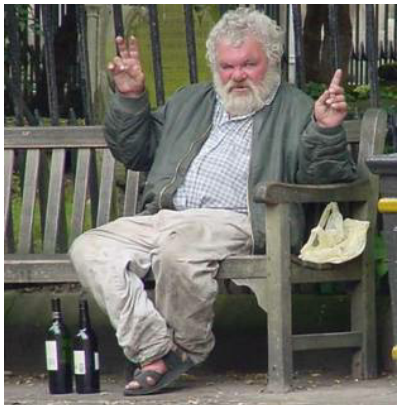

Twenty Four